National curriculum tests

Key stage 2

Practice Paper: Arithmetic A3

First name						
Middle name						
Last name						
Date of birth	Day		Month		Year	
School name						

IMPROVING MATHEMATICS EDUCATION SINCE 2004

Copyright 2016 Emaths | www.emaths.co.uk | For Free Educational Use Only

Key Stage 2 National Curriculum Tests - Practice Paper - Arithmetic

Instructions

You **may not** use a calculator to answer any questions in this test.

Questions and answers

You have **30 minutes** to complete this test.

Work as quickly and as carefully as you can.

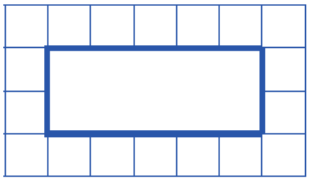

Put your answer in the box for each question.

For questions expressed as common fractions, you should give your answers as common fractions.

All other answers should be given as either whole or decimal numbers.

If you cannot do one of the questions, **go on to the next one**. You can come back to it later if you have time.

If you finish before the end, **go back and check your work**.

Marks

The number under each box at the side of the page tells you the maximum number of marks for each question.

In this test, long division and long multiplication questions are worth **2 marks each**. You will be awarded 2 marks for a correct answer.

You may get 1 mark for showing a formal method.

All other questions are worth **1 mark each**.

If you finish before the end, go back and check your work.

Copyright 2016 Emaths | www.emaths.co.uk | For Free Educational Use Only

Key Stage 2 National Curriculum Tests - Practice Paper - Arithmetic

1 908 + 100 =

1 mark

2 256 × 2 =

1 mark

3 2.4 + 0.3 =

1 mark

Copyright 2016 Emaths | www.emaths.co.uk | For Free Educational Use Only

Key Stage 2 National Curriculum Tests - Practice Paper - Arithmetic

4 29 × 3 =

1 mark

5 8,372 + 429 =

1 mark

6 108 ÷ 9 =

1 mark

Copyright 2016 Emaths | www.emaths.co.uk | For Free Educational Use Only

Key Stage 2 National Curriculum Tests - Practice Paper - Arithmetic

7 327 − 8 =

1 mark

8 4.3 + 0.05 =

1 mark

9 2 × 7 × 3 =

1 mark

Copyright 2016 Emaths | www.emaths.co.uk | For Free Educational Use Only

Key Stage 2 National Curriculum Tests - Practice Paper - Arithmetic

10 $\frac{7}{8} - \frac{2}{8} =$

1 mark

11 $560 \div 8 =$

1 mark

12 $2.03 \times 100 =$

1 mark

Copyright 2016 Emaths | www.emaths.co.uk | For Free Educational Use Only

Key Stage 2 National Curriculum Tests - Practice Paper - Arithmetic

13 $7^2 =$

1 mark

14 40,000 − 300 =

1 mark

15 100 × 10 =

1 mark

Copyright 2016 Emaths | www.emaths.co.uk | For Free Educational Use Only

Key Stage 2 National Curriculum Tests - Practice Paper - Arithmetic

16 960 ÷ 8 =

1 mark

17 40% of 1,200 =

1 mark

18 1.21 × 3 =

1 mark

Copyright 2016 Emaths | www.emaths.co.uk | For Free Educational Use Only

Key Stage 2 National Curriculum Tests - Practice Paper - Arithmetic

19 $\frac{3}{9} + \frac{4}{9} =$

1 mark

20 8,372 + 3,918 =

1 mark

21 1,050 ÷ 5 =

1 mark

Copyright 2016 Emaths | www.emaths.co.uk | For Free Educational Use Only

Key Stage 2 National Curriculum Tests - Practice Paper - Arithmetic

22

13 − 5.93 =

1 mark

23

$$\begin{array}{r} 23 \\ \times \quad 47 \\ \hline \end{array}$$

Show your method

2 marks

24

14.1 − 5.88 =

1 mark

Copyright 2016 Emaths | www.emaths.co.uk | For Free Educational Use Only

Key Stage 2 National Curriculum Tests - Practice Paper - Arithmetic

25

$5 \overline{)3{,}215}$

Show your method

2 marks

26

$\frac{1}{3} \times \frac{1}{5} =$

1 mark

27

85% of 240 =

1 mark

Copyright 2016 Emaths | www.emaths.co.uk | For Free Educational Use Only

Key Stage 2 National Curriculum Tests - Practice Paper - Arithmetic

28 423,455 − 43,772 =

1 mark

29

$$\begin{array}{r} 523 \\ \times \quad 29 \\ \hline \end{array}$$

Show your method

2 marks

30 $13 \times 1\frac{1}{2} =$

1 mark

Copyright 2016 Emaths | www.emaths.co.uk | For Free Educational Use Only

Key Stage 2 National Curriculum Tests - Practice Paper - Arithmetic

31 $20 - 2 \times 9 =$

1 mark

32 $\frac{2}{13} \div 2 =$

1 mark

33 $1\frac{1}{9} - \frac{1}{3} =$

1 mark

Copyright 2016 Emaths | www.emaths.co.uk | For Free Educational Use Only

Key Stage 2 National Curriculum Tests - Practice Paper - Arithmetic

34

$47 \overline{)2{,}632}$

Show your method

2 marks

35

$\frac{2}{3} + \frac{1}{4} =$

1 mark

36

$\frac{7}{9} \div 2$

1 mark

Copyright 2016 Emaths | www.emaths.co.uk | For Free Educational Use Only